How Many - 1

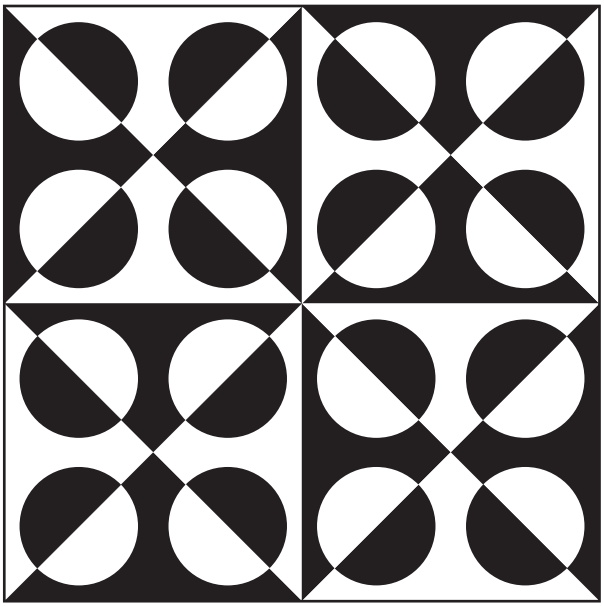

How many ● ?

_____

How many ■ ?

_____

How many ▲ ?

_____

©2020 Mathodology. May not be photocopied or transmitted electronically.

How Many - 2

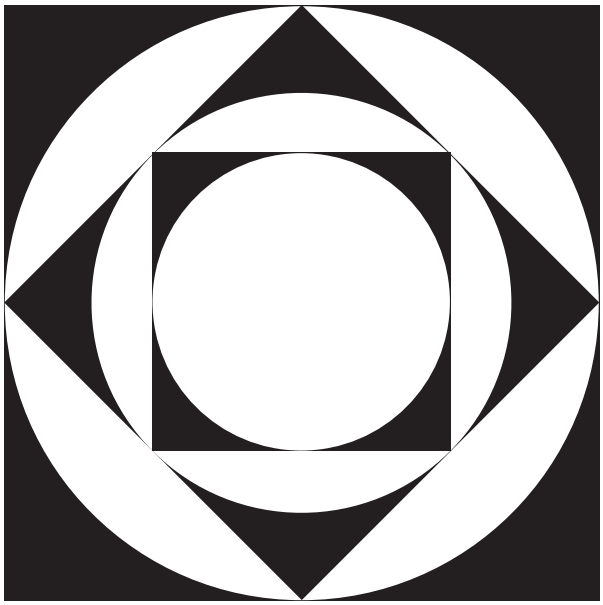

How many ● ?

_____

How many ■ ?

_____

How many ▲ ?

_____

©2020 Mathodology. May not be photocopied or transmitted electronically.

How Many - 3

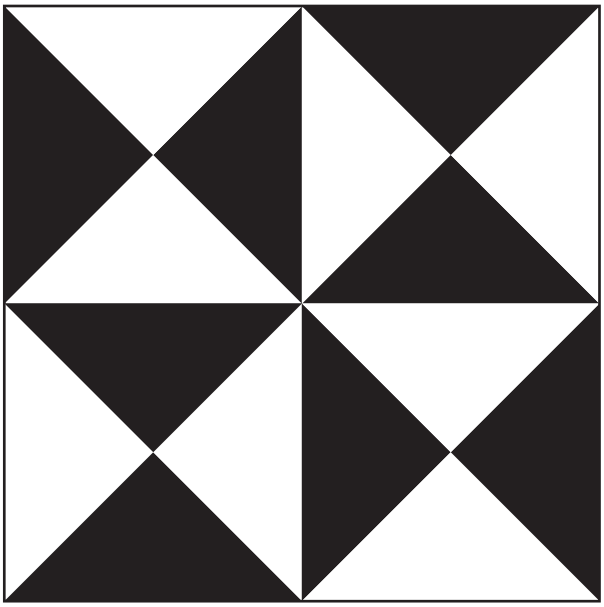

How many ■ ?

_____

How many ▲ ?

_____

©2020 Mathodology. May not be photocopied or transmitted electronically.

How Many - 4

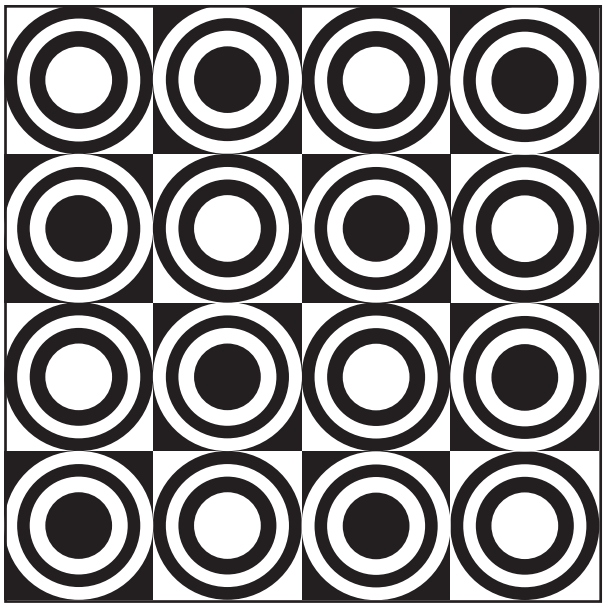

How many ● ?

_____

How many ■ ?

_____

©2020 Mathodology. May not be photocopied or transmitted electronically.

How Many - 5

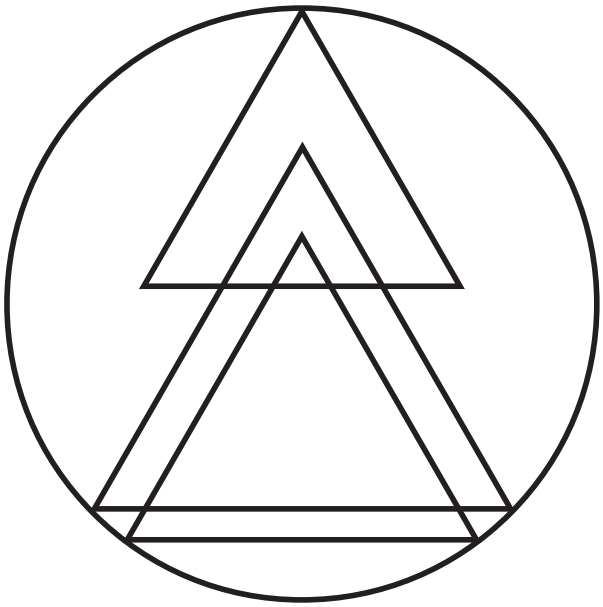

How many ● ?

_____

How many ▲ ?

_____

©2020 Mathodology. May not be photocopied or transmitted electronically.

How Many - 6

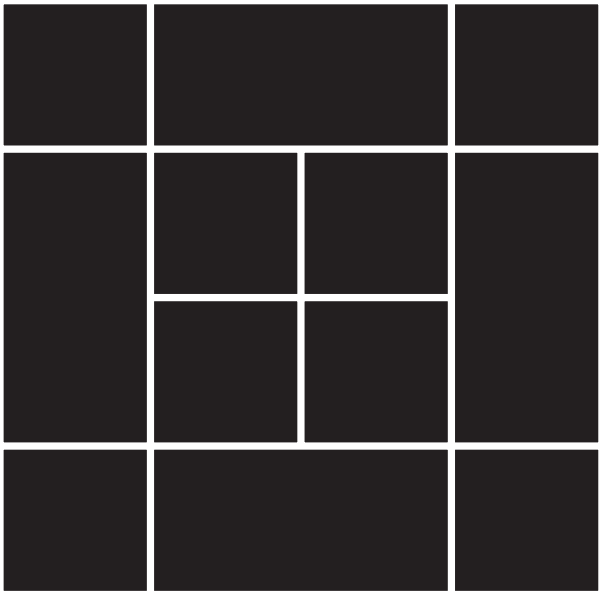

How many ■ ?

_____

©2020 Mathodology. May not be photocopied or transmitted electronically.